The table below shows how many miles those 2020 models can go on one gallon of gasoline.

Cars	Miles	Cars	Miles
RAV4 (Toyota) 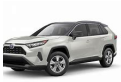	30	Sierra (GMC) 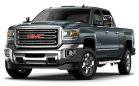	18
Altima (Nissan) 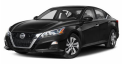	32	Envision (Buick) 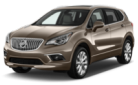	25
FIT (Honda) 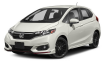	36	Silverado (Chevrolet) 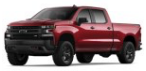	16
Equinox (Chevrolet) 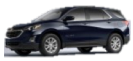	28	Grand Caravan (Dodge) 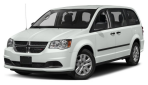	20
F150 (Ford) 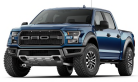	19	Prius C (hybrid) (Toyota) 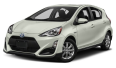	46

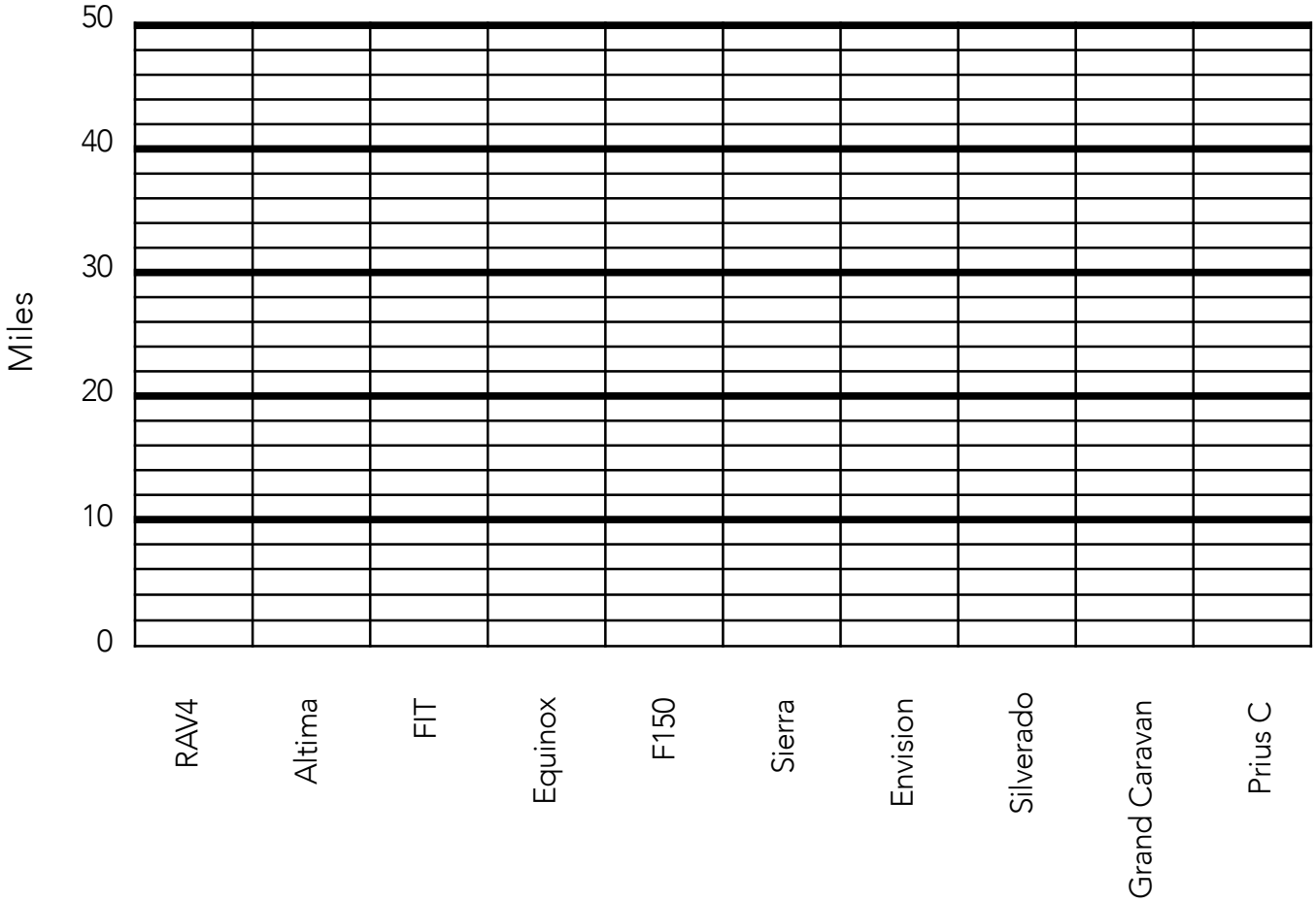

❖ Make a bar graph using the table. The first one is done for you.

Copyright @ Blueggs Environmental Education Ltd.

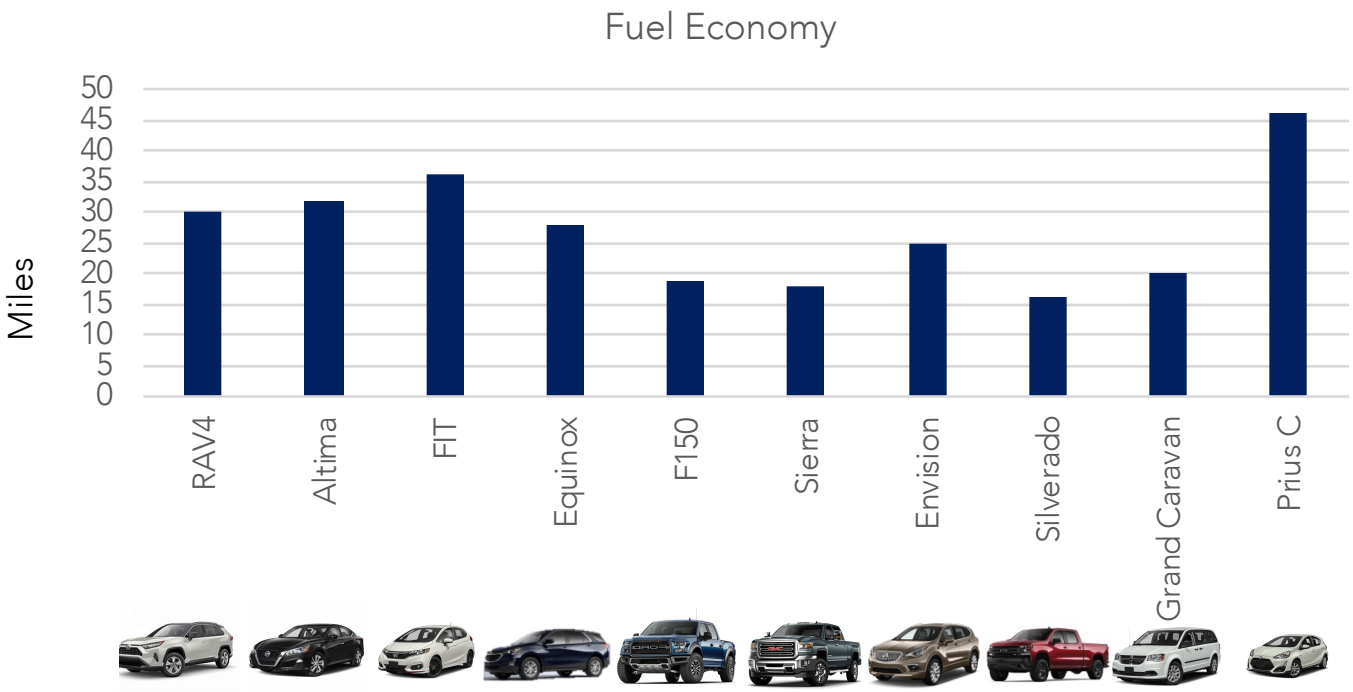

The bar graph below shows how many miles those 2020 models can go on one gallon of gasoline.

1. Which car can go the farthest on one gallon of gasoline?

2.

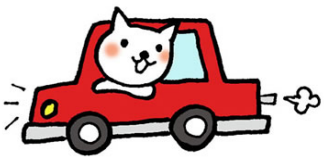

Which car can go the least far on one gallon of gasoline?

3. Use < , > or = to show how far the car go on one gallon of gasoline.

For example, RAV4 < Prius C

Altima	( )	Grand Caravan
F150	( )	Silverado
Envision	( )	Equinox
FIT	( )	RAV4

Copyright @ Blueggs Environmental Education Ltd.

Answer Key

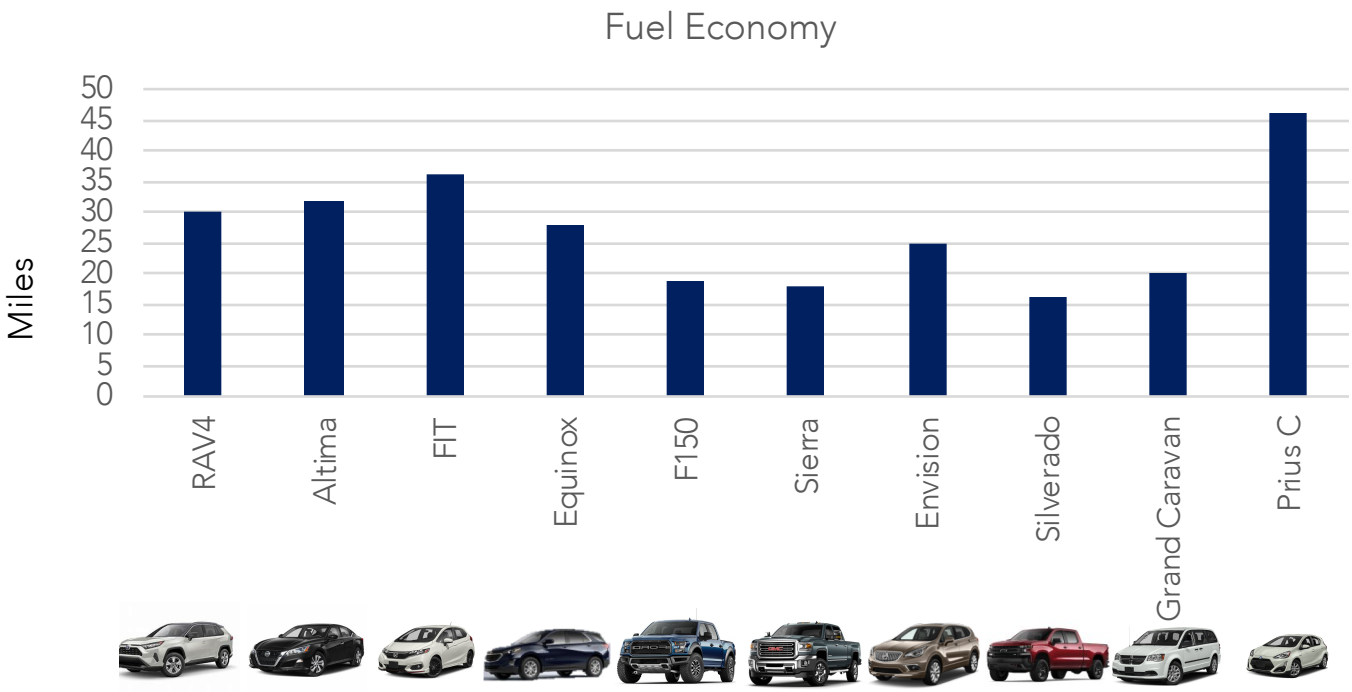

The bar graph below shows how many miles those 2020 models can go on one gallon of gasoline.

1. Which car can go the farthest on one gallon of gasoline?

Prius C

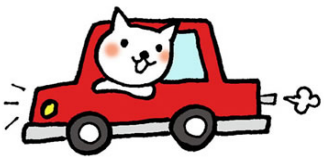

2. Which car can go the least far on one gallon of gasoline?

Silverado

3. Use < , > or = to show how far the car go on one gallon of gasoline.

For example, RAV4 < Prius C

Altima > Grand Caravan

F150 > Silverado

Envision < Equinox

FIT > RAV4

Copyright @ Blueggs Environmental Education Ltd.